Comparative Development Experiences of India and its Neighbours

Choose the correct alternative.

Question 1.
The Great Leap Forward campaign in China focused on _____
(a) widespread industrialization
(b) new agricultural strategy
(c) privatization
(d) economic reforms

▼ Answer

Answer: (a) widespread industrialization

Question 2.
The growth rate of the population is highest in which of the following country?
(a) India
(b) China
(c) Pakistan
(d) None of these

▼ Answer

Answer: (c) Pakistan

Question 3.
Introduction of Economic Reform in Pakistan took place in _____
(a) 1978
(b) 1980
(c) 1988
(d) 1991

▼ Answer

Answer: (c) 1988

Question 4.
With which of the following concepts is the commune system associated?
(a) Industrialisation
(b) Human rights
(c) SEZs
(d) Equal distribution of land

▼ Answer

Answer: (d) Equal distribution of land

Get More Learning Materials Here : CLICK HERE www.studentbro.in

Question 5.
Which of the following is not an indicator of human development?
(a) Density of Population
(b) GDP per capita
(c) Literacy rate
(d) Life expectancy at birth

▼ Answer

Answer: (a) Density of Population

Question 6.
Which of the following is a feature pertaining to the Indian economy?
(a) One child norm
(b) Growth due to manufacturing sector
(c) High degree of urbanization
(d) Growth due to service sector

▼ Answer

Answer: (d) Growth due to service sector

Question 7.
When did China announce its first five-year plan?
(a) 1951
(b) 1956
(c) 1953
(d) 1961

▼ Answer

Answer: (c) 1953

Question 8.
Which of the following countries ranks first in the development experience?
(a) India
(b) China
(c) Pakistan
(d) None of these

▼ Answer

Answer: (b) China

Question 9.
What was the fertility rate in Pakistan as in 2018?
(a) 1.6
(b) 2.6

Get More Learning Materials Here : CLICK HERE www.studentbro.in

(c) 3.6
(d) 3.6

▼ Answer

Answer: (c) 3.6

Question 10.
Which of the following countries has introduced the one-child norm?
(a) China
(b) India
(c) Pakistan
(d) Bangladesh

▼ Answer

Answer: (a) China

Question 11.
Which of the following countries was faster in shifting its workforce from agriculture to the service sector?
(a) India
(b) Pakistan
(c) China
(d) Both (a) and (b)

▼ Answer

Answer: (b) Pakistan

Question 12.
Which of the following is not an indicator of human development?
(a) Density of population
(b) GDP per capita
(c) Life expectancy at birth
(d) Literacy rate

▼ Answer

Answer: (a) Density of population

Question 13.
With which of the following concepts is the commune system associated?
(a) Industrialisation
(b) Human rights
(c) Equal distribution of land
(d) Special Economic Zones

Get More Learning Materials Here : CLICK HERE www.studentbro.in

▼ Answer

Answer: (c) Equal distribution of land

Question 14.
How many people died in the devastating earthquake that took place in Pakistan in 2005?
(a) 45,000
(b) 55,000
(c) 65,000
(d) 75,000

▼ Answer

Answer: (d) 75,000

Fill in the blanks with the correct word.

Question 15.
China has recently started moving towards a _____ system.

▼ Answer

Answer: democratic

Question 16.
People's Republic of China was established in _____

▼ Answer

Answer: 1949

Question 17.
Pakistan's five-year plan is now called the _____ Development Plan.

▼ Answer

Answer: Medium-term

Question 18.
_____ introduced the Great Proletarian Cultural Revolution in 1695 in China.

▼ Answer

Answer: Mao

Question 19.
In the 1970s, nationalisation of capital goods industries took place in _____

Get More Learning Materials Here : CLICK HERE www.studentbro.in

▼ Answer

Answer: Pakistan

Question 20.
In India and Pakistan, the service sector accounts for more than _____ percent of GDP.

▼ Answer

Answer: 50

Question 21.
Lack of _____ freedom and its implications for human rights are major concerns in China.

▼ Answer

Answer: political

State whether the following statements are True or False.

Question 22.
Regional and global economic groupings are formed to protest against the free flow of goods and services between nations.

▼ Answer

Answer: False

Question 23.
India and Pakistan adopted similar strategies for social and economic development.

▼ Answer

Answer: True

Question 24.
Pakistan introduced a variety of regulated policy framework for import substitution industrialization.

▼ Answer

Answer: True

Question 25.
China received financial support from western nations.

▼ Answer

Get More Learning Materials Here : CLICK HERE www.studentbro.in

Answer: False

Question 26.
In all the three economies, the industry and service sectors have less proportion of workforce but contribute more in terms of output.

▼ Answer

Answer: True

Question 27.
China's growth is mainly contributed by the industrial sector and India's growth by the service sector.

▼ Answer

Answer: True

Match the alternatives given in Column II with respective terms in Column I.

Question 28.

Column I	Column II
(i) New Economic Policy in India	(a) High degree of urbanization
(ii) The Great Leap Forward (GLF) campaign in China	(b) 1988
(iii) Reforms initiated in Pakistan	(c) 152
(iv) Contributes a major share in India's GDP	(d) Industrial Sector
(v) Contributes a major share in China's GDP	(e) Very high fertility rate
(vi) Feature of the Indian economy	(f) 1991
(vii) Feature of China's economy	(g) Service Sector
(viii) Feature of Pakistan's economy	(h) High density of population
(ix) India's HDI Rank	(i) 129
(x) Pakistan's HDI Rank	(j) 1958

▼ Answer

Answer:

Get More Learning Materials Here : CLICK HERE www.studentbro.in

Column I	Column II
(i) New Economic Policy in India	(f) 1991
(ii) The Great Leap Forward (GLF) campaign in China	(j) 1958
(iii) Reforms initiated in Pakistan	(b) 1988
(iv) Contributes a major share in India's GDP	(g) Service Sector
(v) Contributes a major share in China's GDP	(d) Industrial Sector
(vi) Feature of the Indian economy	(h) High density of population
(vii) Feature of China's economy	(a) High degree of urbanization
(viii) Feature of Pakistan's economy	(e) Very high fertility rate
(ix) India's HDI Rank	(i) 129
(x) Pakistan's HDI Rank	(c) 152

Get More Learning Materials Here : CLICK HERE www.studentbro.in